Please help your child to count the objects in each box and then record what is one less and one more than this initial number.

For example…

One less..	*Total number of objects..*	*One more..*
6	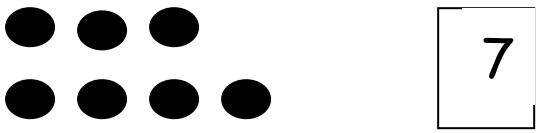 7	8

One less..	*Total number of objects..*	*One more..*
	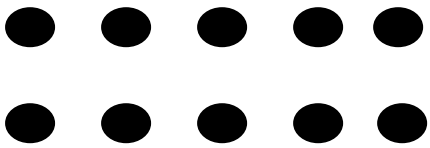	

One less..	*Total number of objects..*	*One more..*
	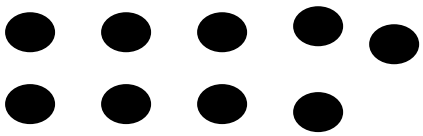	

One less..	*Total number of objects..*	*One more..*
	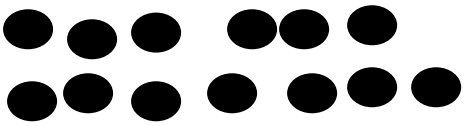	

One less..	*Total number of objects..*	*One more..*
	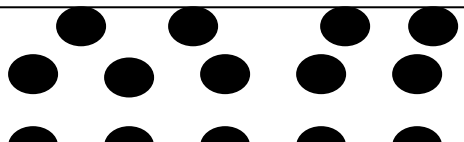	